PUBLIC SCHOOL DARBHANGA

SESSION (2020-21)
CLASS-IX
MATHEMATICS
HERON'S FORMULA
WORKSHEET
(REVISION)

1.

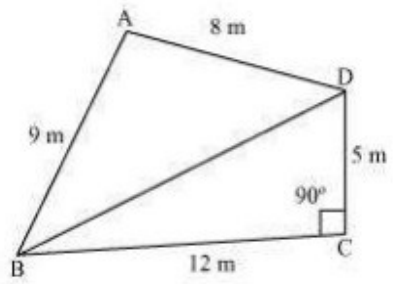

A park, in the shape of a quadrilateral ABCD, has ∠C = 90°, AB = 9 m, BC = 12 m, CD = 5 m and AD = 8 m. How much area does it occupy?

2.

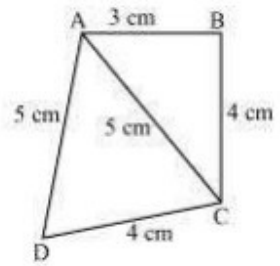

Find the area of a quadrilateral ABCD in which AB = 3 cm, BC = 4 cm, CD = 4 cm, DA = 5 cm and AC = 5 cm.

3.

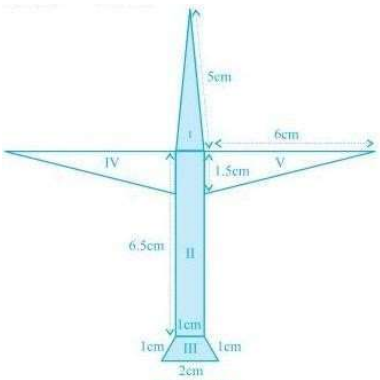

Fig. 12.15

Radha made a picture of an aeroplane with coloured paper as shown in Fig 12.15. Find the total area of the paper used.

4. **A triangle and a parallelogram have the same base and the same area. If the sides of the triangle are 26 cm, 28 cm and 30 cm, and the parallelogram stands on the base 28 cm, find the height of the parallelogram.**
5.

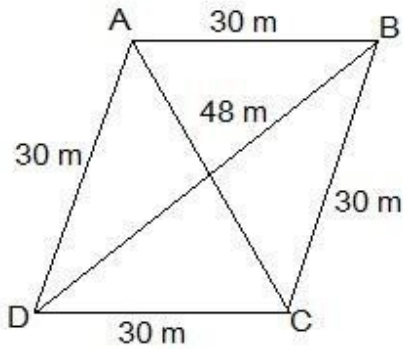

A rhombus shaped field has green grass for 18 cows to graze. If each side of the rhombus is 30 m and its longer diagonal is 48 m, how much area of grass field will each cow be getting?

6.

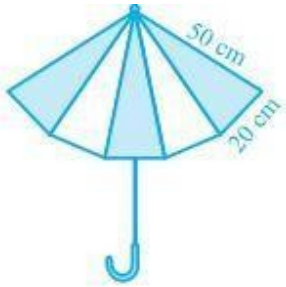

Fig. 12.16

An umbrella is made by stitching 10 triangular pieces of cloth of two different colours (see Fig.12.16), each piece measuring 20 cm, 50 cm and 50 cm. How much cloth of each colour is required for the umbrella?